6 ALGEBRA

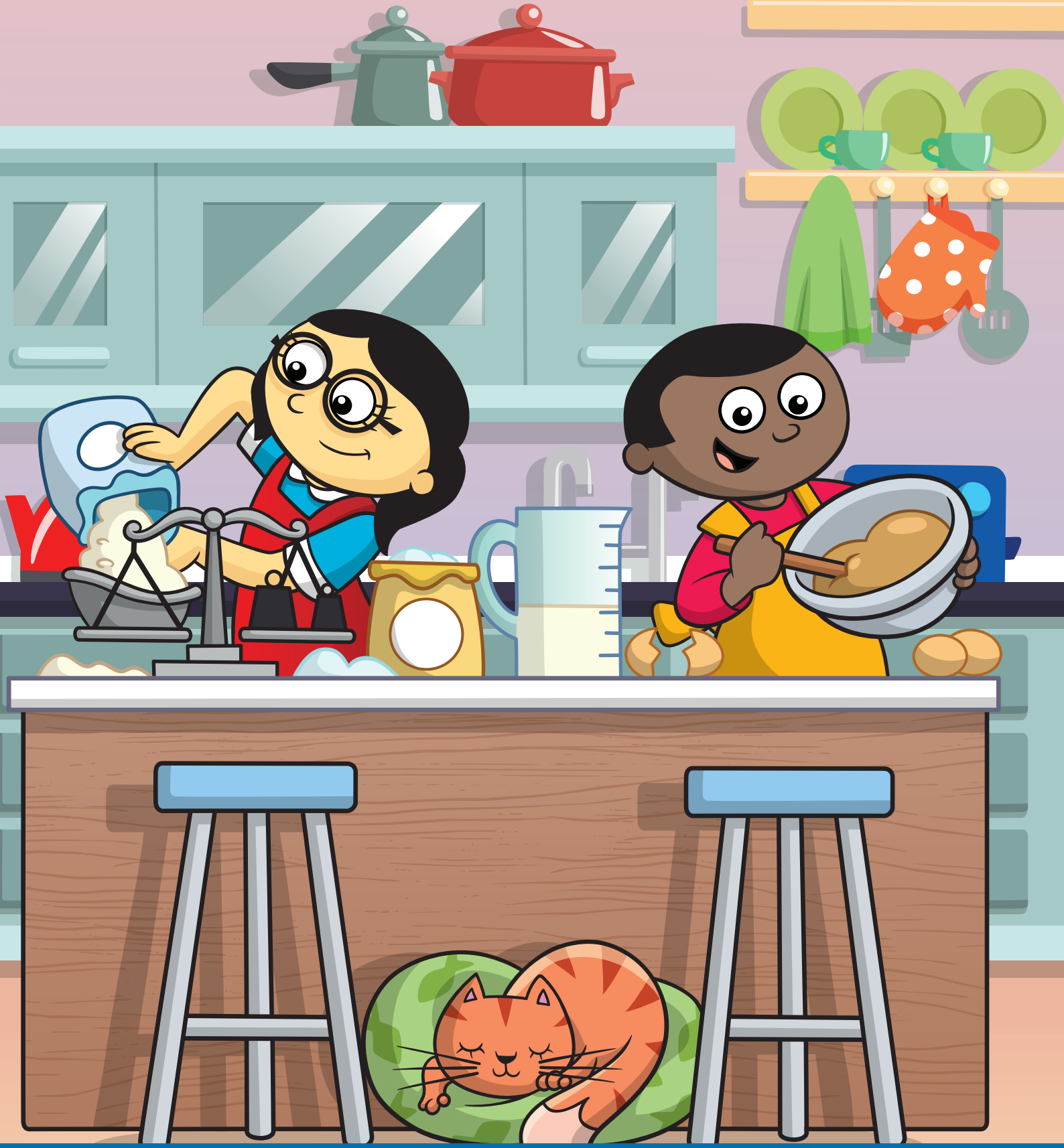

From White Rose Maths schemes for Year 6 Spring Term

BLOCK 3 - ALGEBRA

1

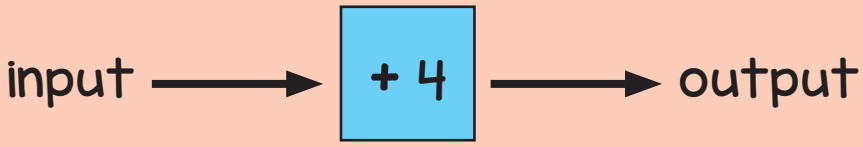

Here is a function machine.

Complete the sentences.

When the input is 8, the output is ☐

When the input is ☐, the output is 9

2 If ★ = 5 and ☺ = 8, find the total of each row and column.

★	★	☺	
★	♥	☺	19
♥	♥	☺	
	17		

© White Rose Maths 2020

3 c and d represent positive integer variables.

$$c + d = 7$$

Complete the table to show possible values of c and d.

c	d

Here is another equation.

$$x + y = 10$$

If $x = 4.5$, what is the value of y?

© White Rose Maths 2020

4 Solve the equations to find the unknown value.

Use the bar models to help you.

$x + 4 = 7$

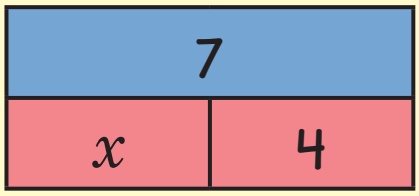

$b - 5 = 7$

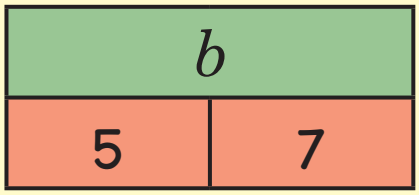

$4c = 20$

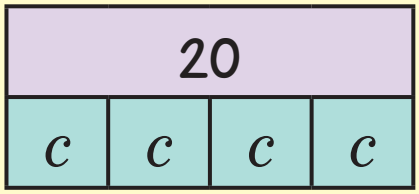

© White Rose Maths 2020

5

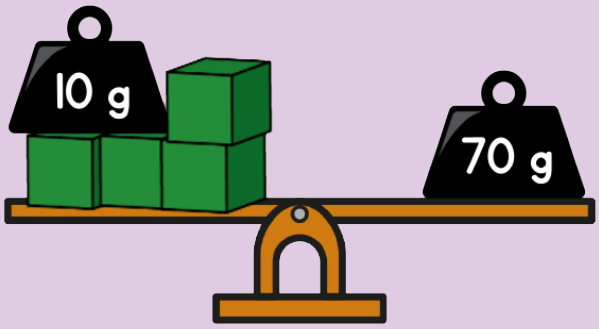

Kim is balancing objects.

What is the mass of one of the cubes?

6 If $p = 8$, what is the value of $2p + 7$?

© White Rose Maths 2020

7

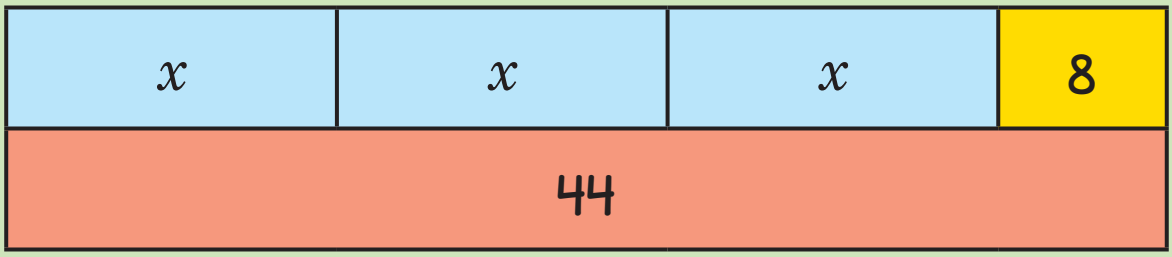

Huan draws a bar model to help him solve

$3x + 8 = 44$

Solve the equation $3x + 8 = 44$

8 Solve $10y - 4 = 86$

© White Rose Maths 2020

9

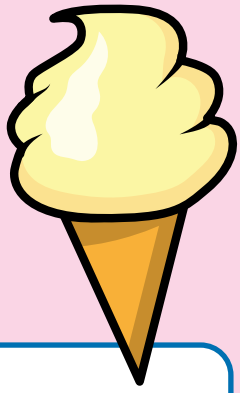

Dexter is selling ice creams.

He uses this formula to work out the price where s is the number of scoops and t is the number of toppings.

$$\text{price} = £1.50s + £0.60t$$

Work out the cost of an ice cream with 3 scoops and 2 toppings.

Dani buys an ice cream that costs £2.70

How many scoops does she have?

How many toppings does she have?

© White Rose Maths 2020

Answers

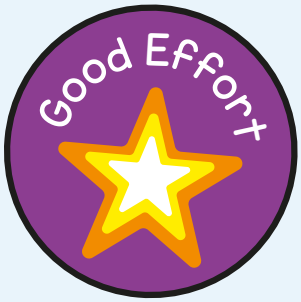

1. When the input is 8, the output is **12**
   When the input is **5**, the output is 9

2.

★	★	☺	18
★	♥	☺	19
♥	♥	☺	20
16	17	24	

3.

c	d
1	6
2	5
3	4
4	3
5	2
6	1

$y = 5.5$

4. $x = 3$
   $b = 12$
   $c = 5$

5. 15 g

6. 23

7. $x = 12$

8. $y = 9$

9. £5.70
   1 scoop, 2 toppings

© White Rose Maths 2020