2 TIME

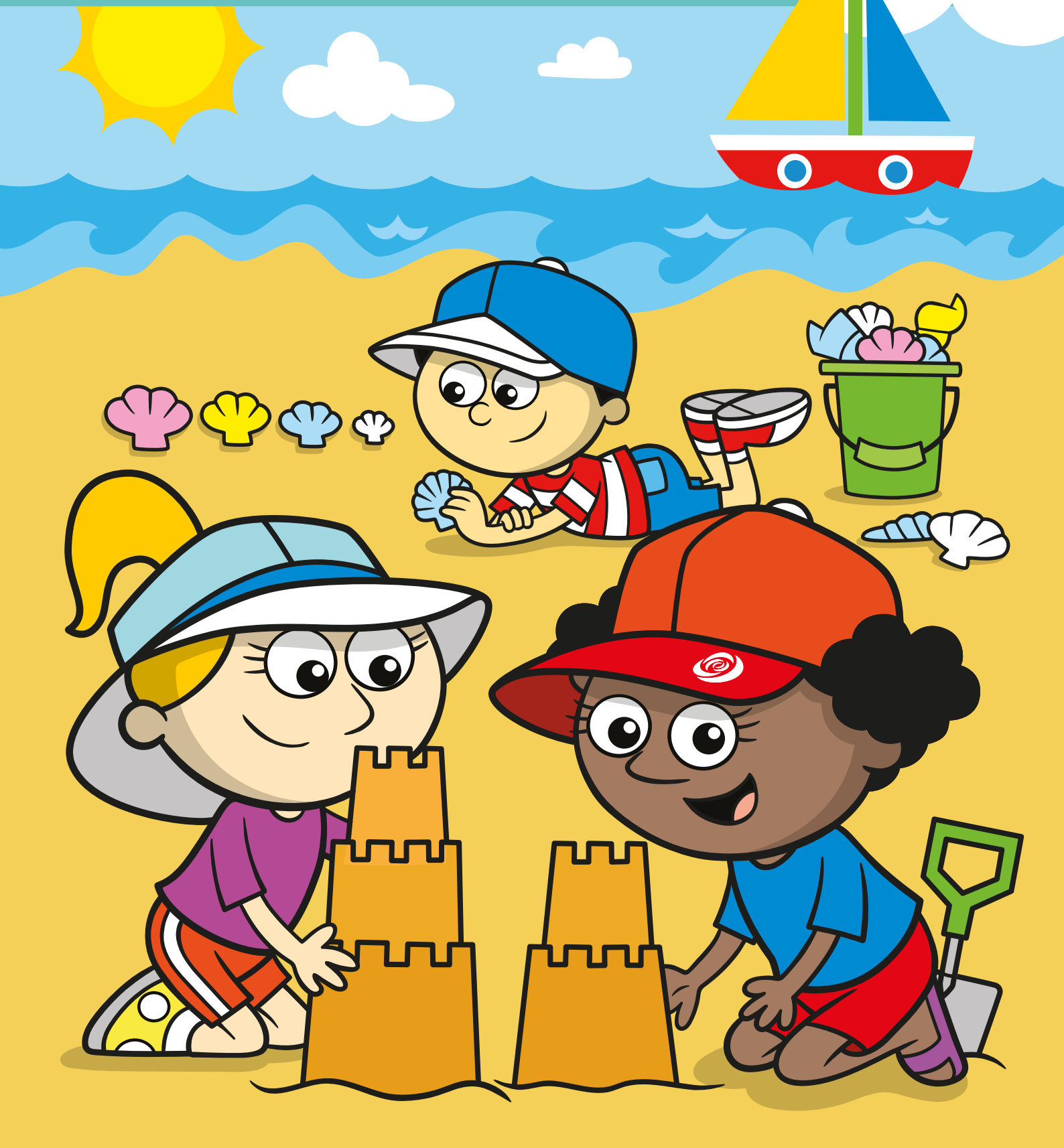

From White Rose Maths schemes for Year 2 Summer Term

BLOCK 2 - TIME

1 Match the clocks to the times.

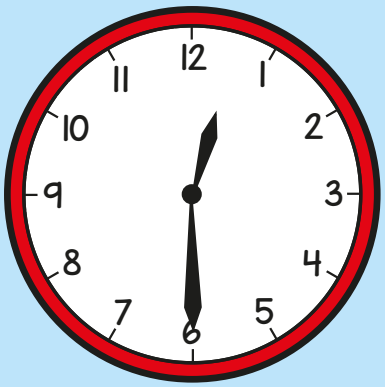

9 o'clock

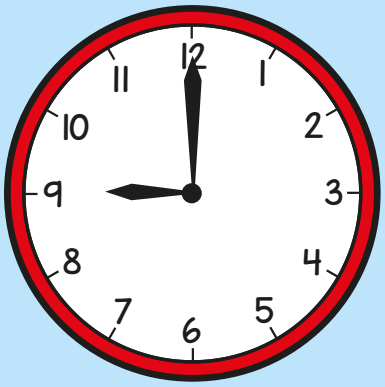

half past 9

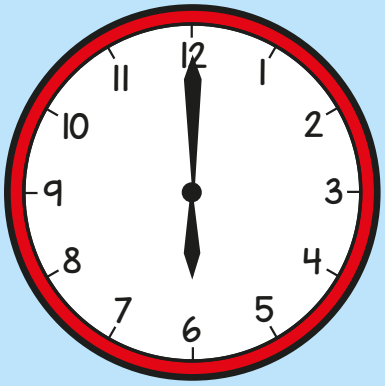

half past 12

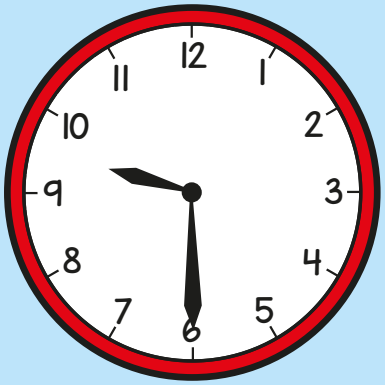

6 o'clock

© White Rose Maths 2020

2 Write the times shown on the clocks.

Use the word bank to help you.

quarter past

quarter to

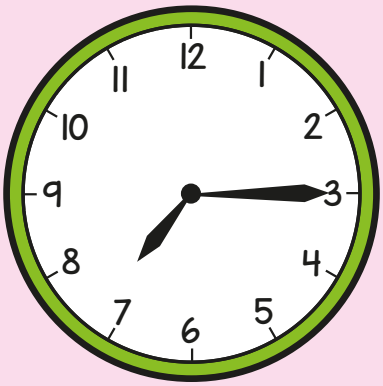

_____

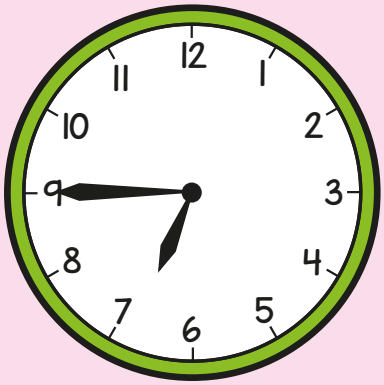

_____

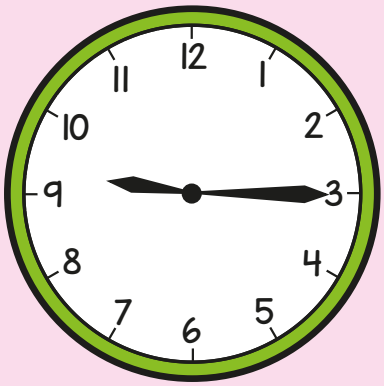

_____

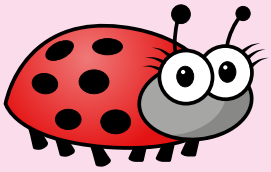

© White Rose Maths 2020

3 Draw the hands on the clocks to show the times.

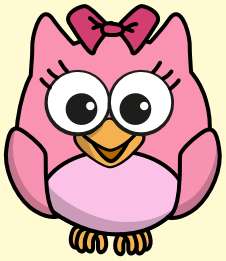

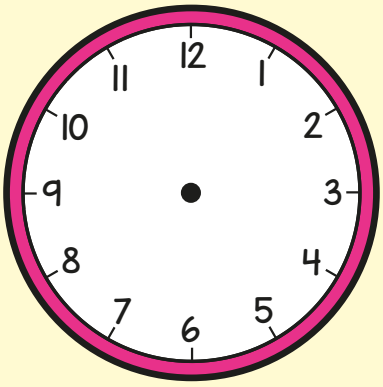

ten past 8

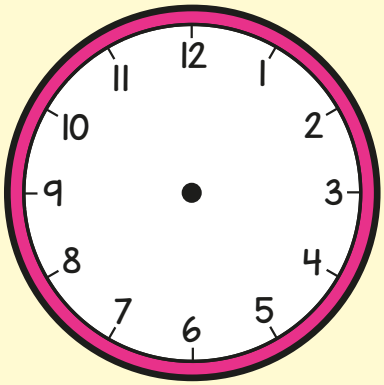

twenty-five to 4

4

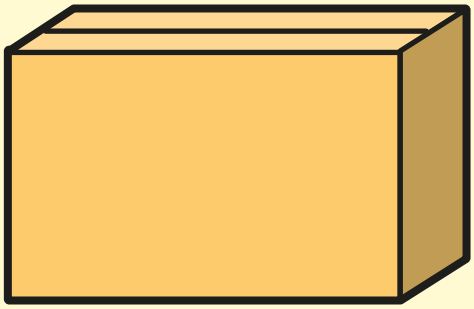

A machine fills one box every minute.

How many boxes does it fill in half an hour?

☐ boxes

© White Rose Maths 2020

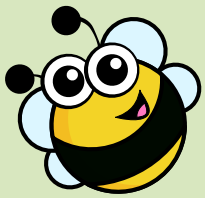

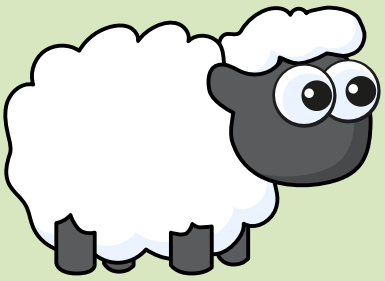

5 Order the times from shortest to longest.

quarter of an hour

half an hour

25 minutes

10 minutes

shortest _____

_____

_____

longest _____

© White Rose Maths 2020

6

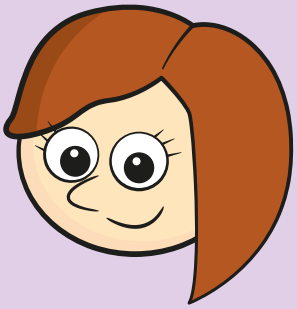

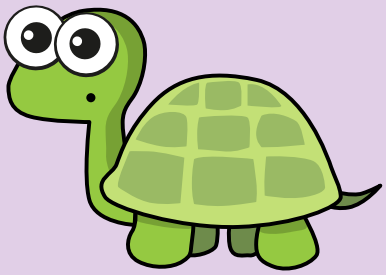

Rosie sets off to school at 25 past 8

She arrives at school at quarter to 9

How long was Rosie's journey?

Answers

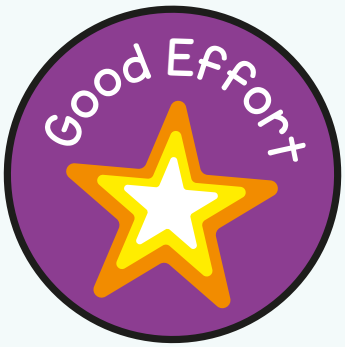

1

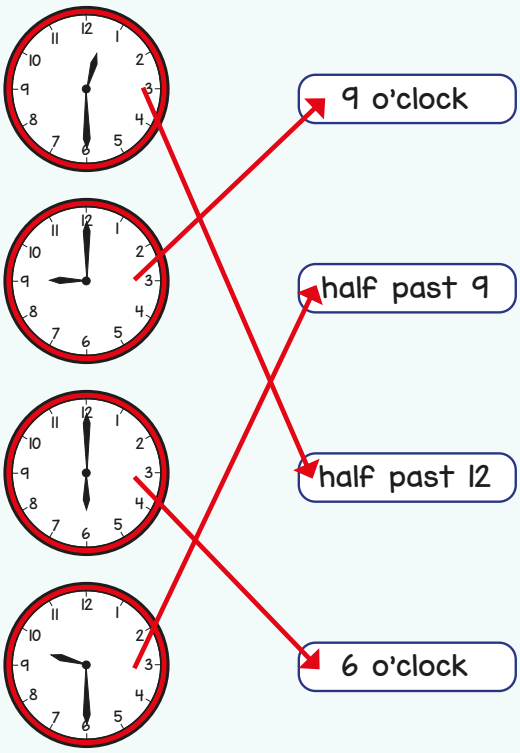

2 quarter past 7
quarter to 7
quarter past 9

3

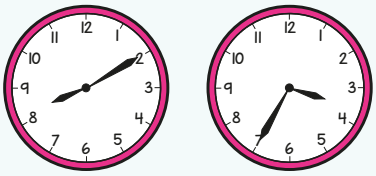

4 30 boxes

5 10 minutes
quarter of an hour
25 minutes
half an hour

6 20 minutes

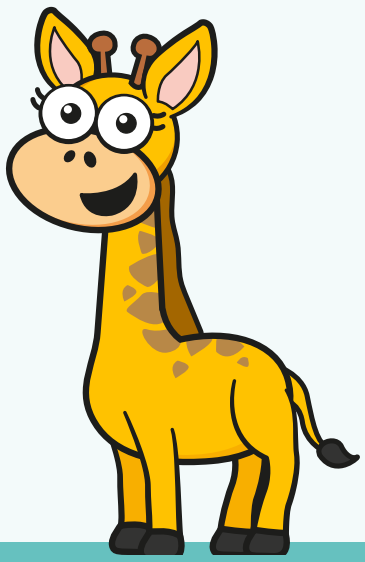

© White Rose Maths 2020