3 TIME

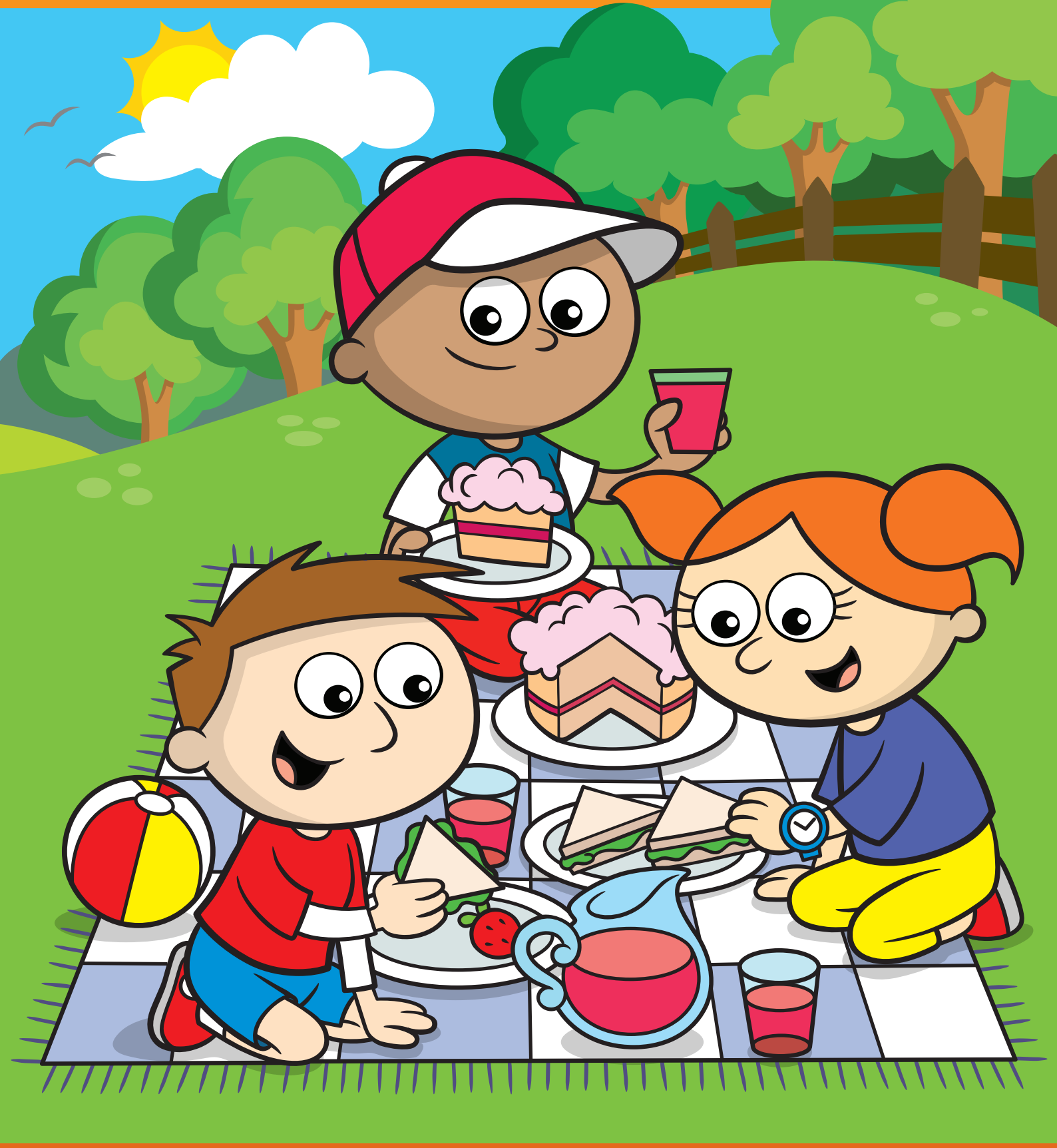

From White Rose Maths schemes for Year 3 Summer Term

BLOCK 2 - TIME

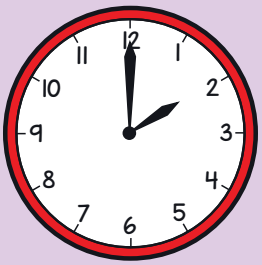

1 Here is a clock.

Use the words to complete the sentences.

short **long**

The _____ hand is the minute hand.

The _____ hand is the hour hand.

2 Complete the sentences.

There are ☐ minutes in an hour.

There are ☐ minutes in three-quarters of an hour.

There are ☐ minutes in an hour and a half.

© White Rose Maths 2020

3 Match the clocks to the times.

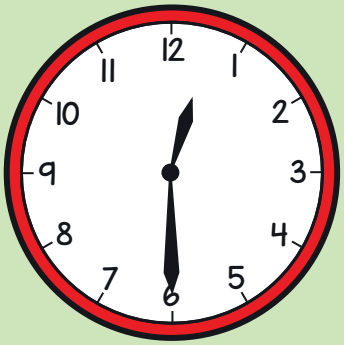

20 past 9

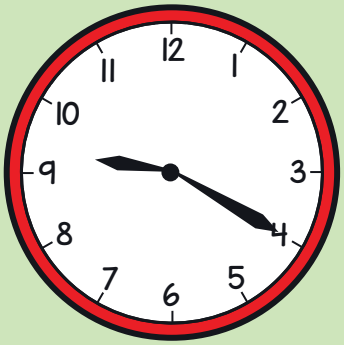

half past 12

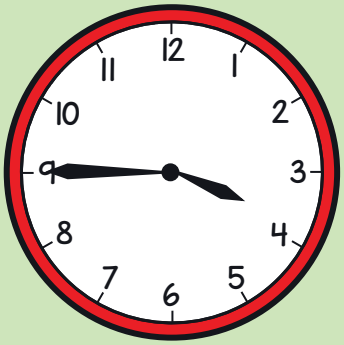

half past 1

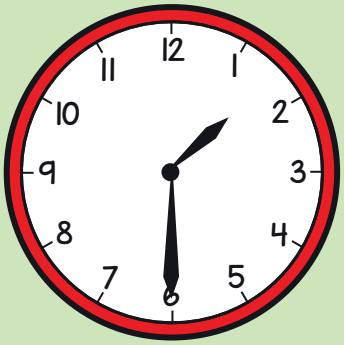

quarter to 4

© White Rose Maths 2020

4 Order the times from shortest to longest.

A	B	C
1 hour 20 minutes	one and a quarter hours	90 minutes

shortest _____ longest

© White Rose Maths 2020

5

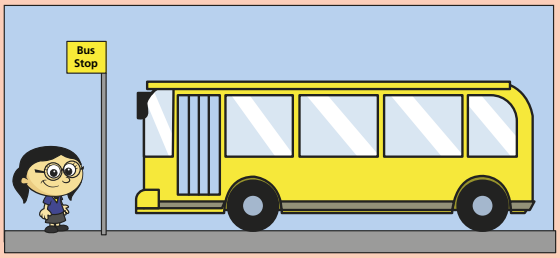

Annie leaves her house at 5 minutes to 8

She walks 20 minutes to the bus stop.

What time does she arrive at the bus stop?

Write your answer in words.

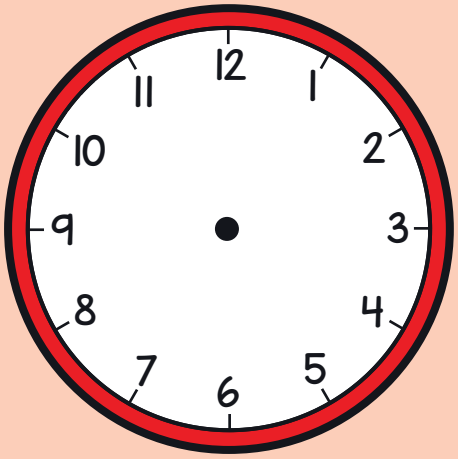

Brett is walking from his house to school.

- The walk is 25 minutes long.
- He arrives at 10 minutes to 9

What time does he leave the house?

Draw the time on the clock.

© White Rose Maths 2020

6 Circle am or pm for each statement.

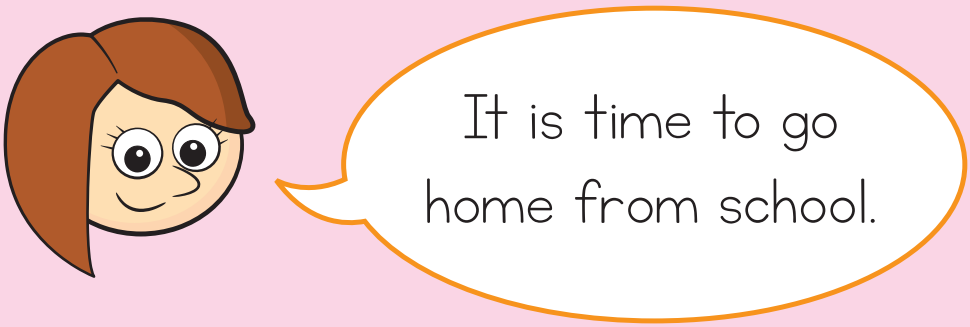

am **pm**

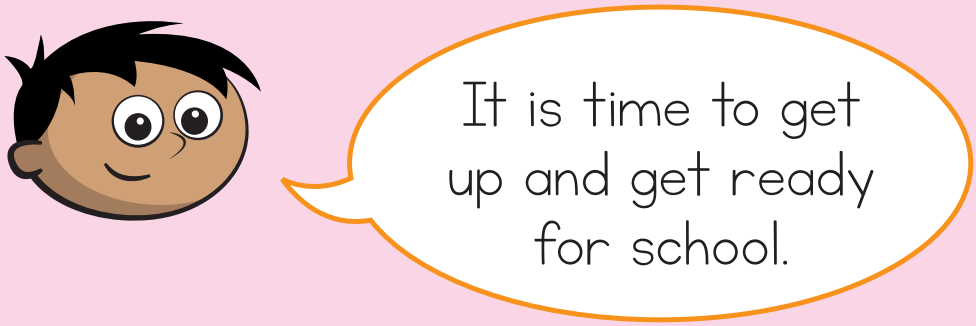

am **pm**

7 There are 24 hours in a day.

How many hours are there in a weekend?

How many days is 72 hours?

© White Rose Maths 2020

Answers

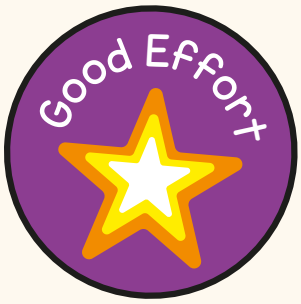

1. The **long** hand is the minute hand.
   The **short** hand is the hour hand.

2. There are **60** minutes in an hour.
   There are **45** minutes in three-quarters of an hour.
   There are **90** minutes in an hour and a half.

3. 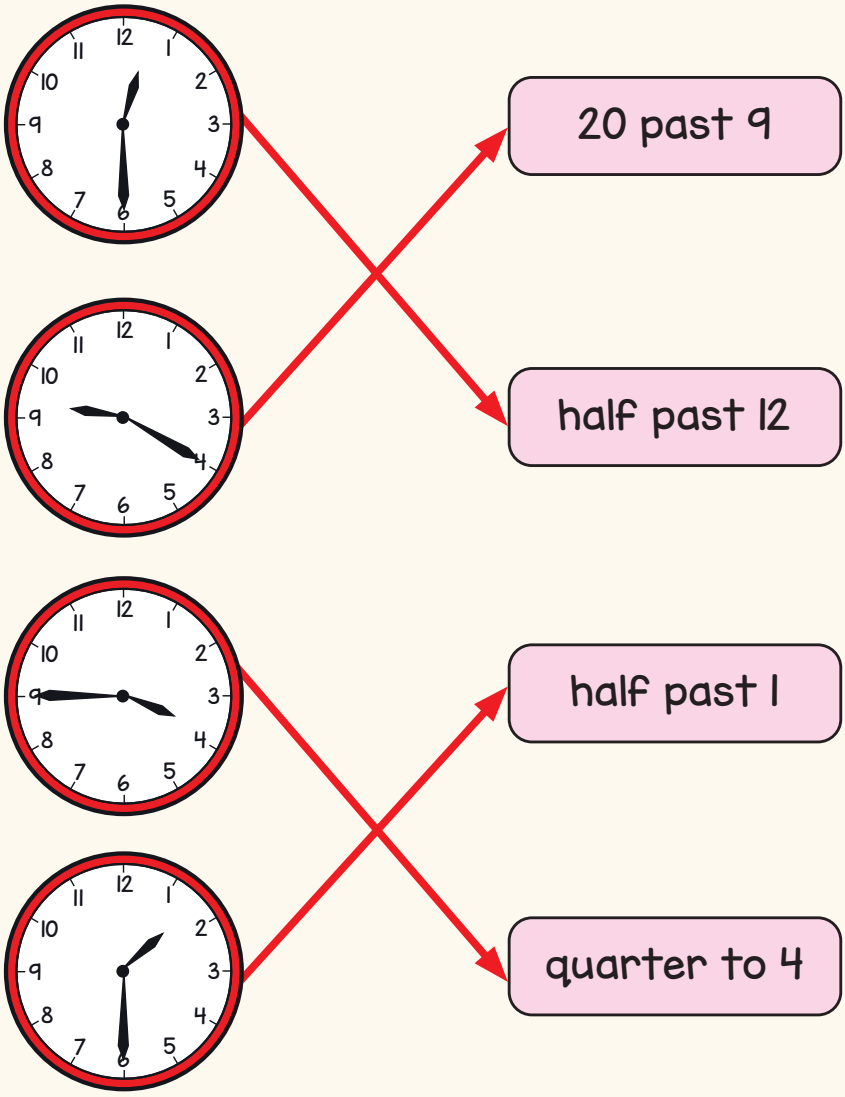

© White Rose Maths 2020

4 B A C

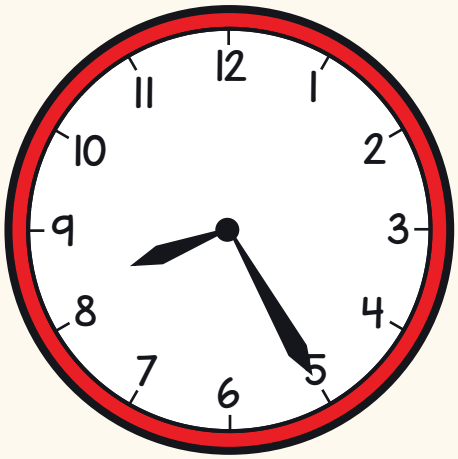

5 Quarter past 8 or 15 minutes past 8

6 pm

am

7 48 hours

3 days

© White Rose Maths 2020