3 MEASUREMENT

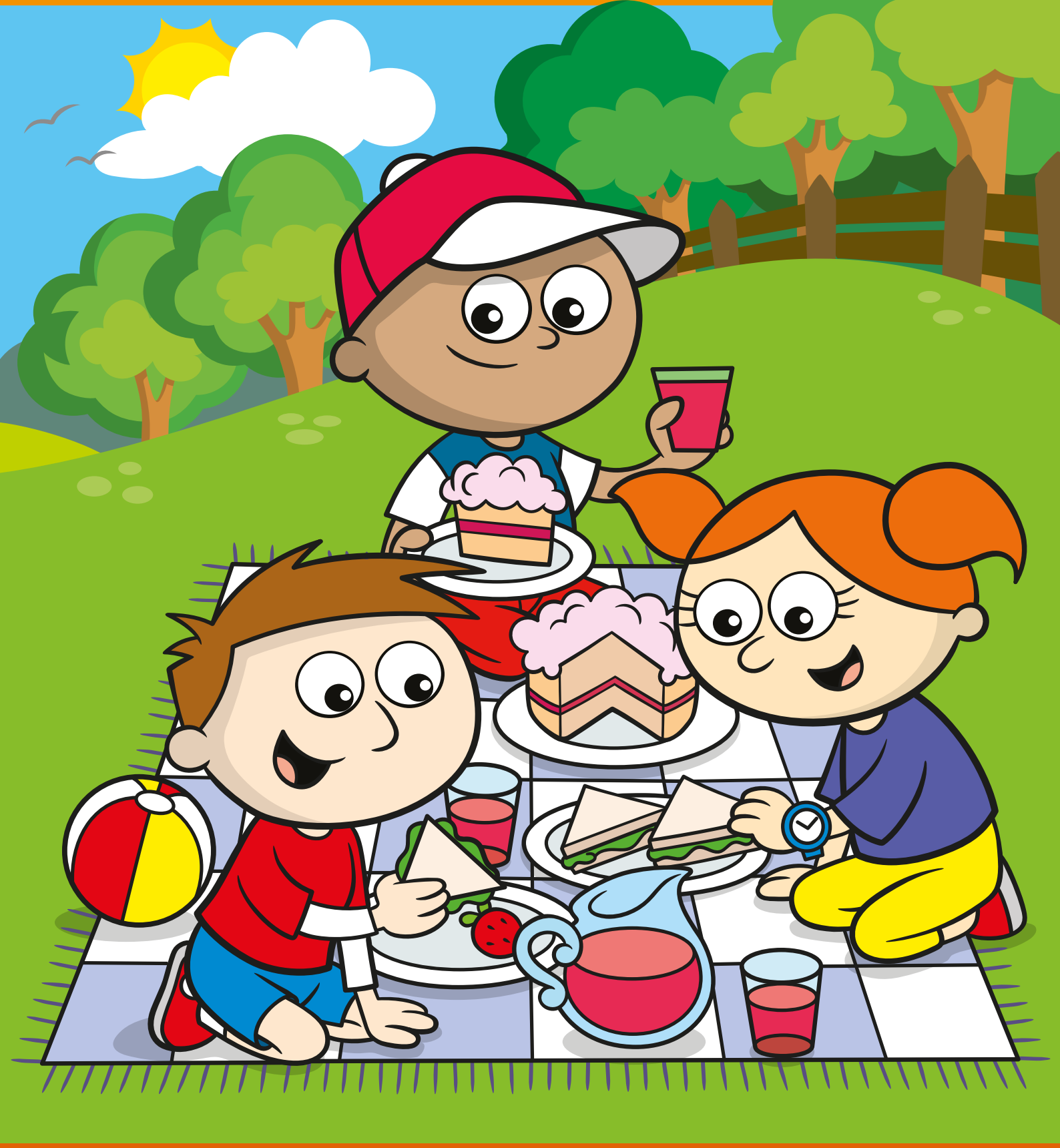

From White Rose Maths schemes for Year 3 Summer Term

BLOCK 4 - MEASUREMENT

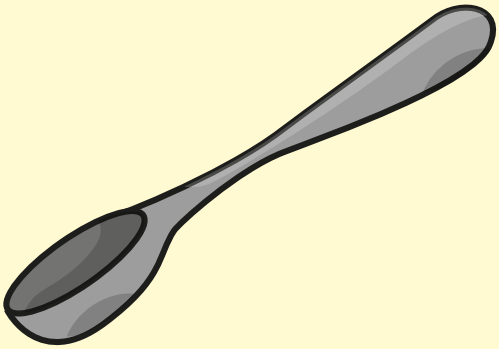

1 Circle the most appropriate unit to measure the capacity of a teaspoon.

g kg ml l

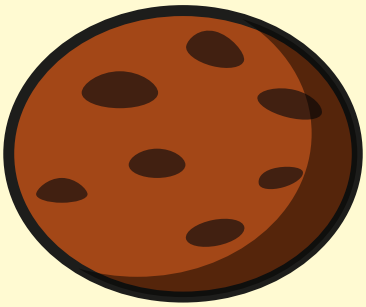

2 Circle the most appropriate unit to measure the weight of a cookie.

g kg ml l

© White Rose Maths 2020

3

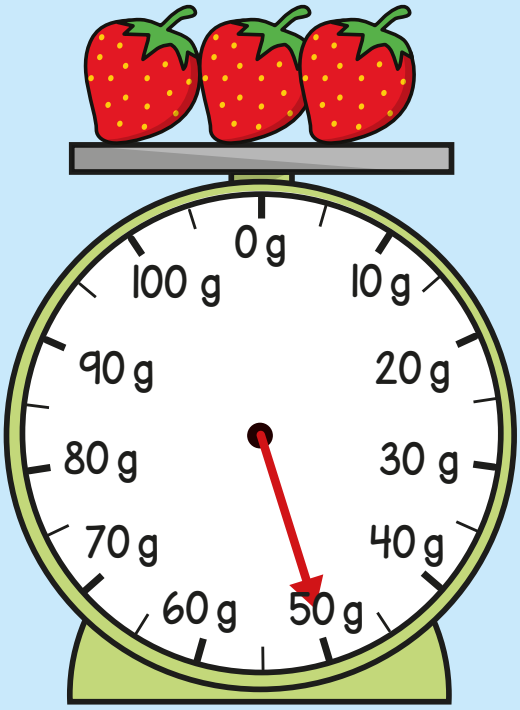

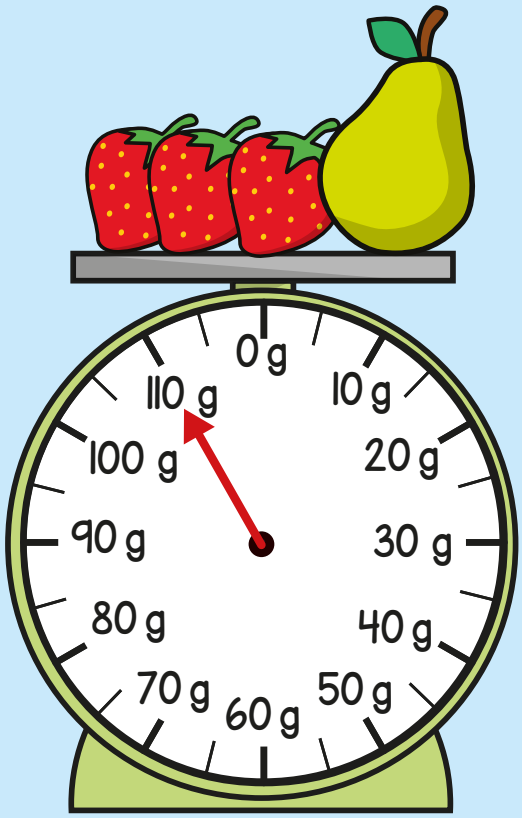

What is the mass of the strawberries?

g

What is the mass of the pear?

g

© White Rose Maths 2020

4

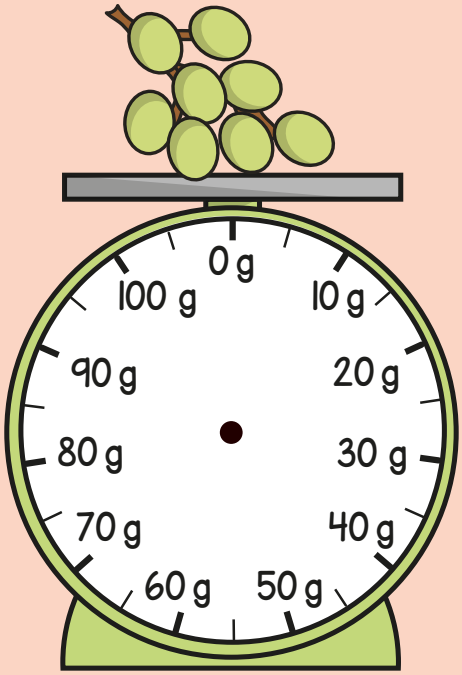

The bunch of grapes has a mass of 75 g.

Draw an arrow on the scale to show the mass of the grapes.

5 Write <, > or = to make the statements correct.

500 g ◯ 5 kg

500 g + 200 g ◯ 450 g + 250 g

2 litres 100 ml ◯ 1 litre 850 ml

© White Rose Maths 2020

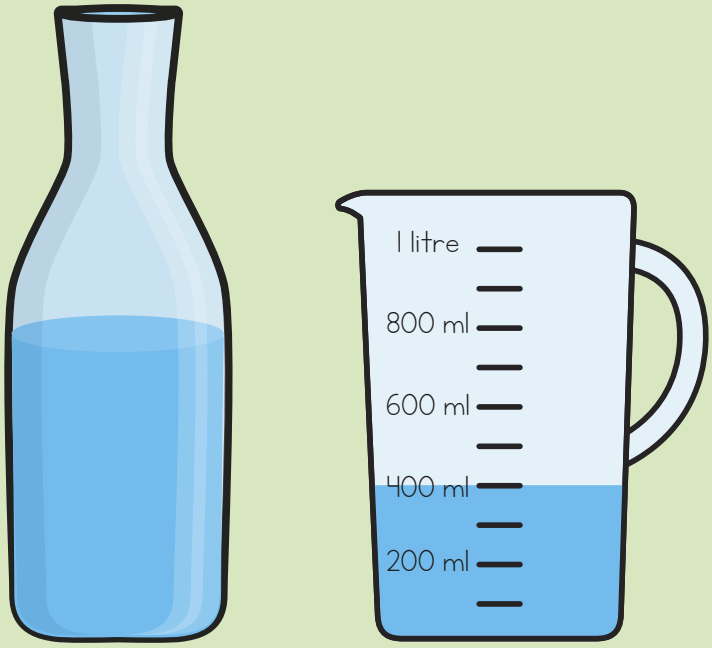

6 Kim has a bottle of water.

She pours some water into the jug.

She has 1 litre 350 ml of water left in the bottle.

How much water was in the bottle at the start?

© White Rose Maths 2020

7

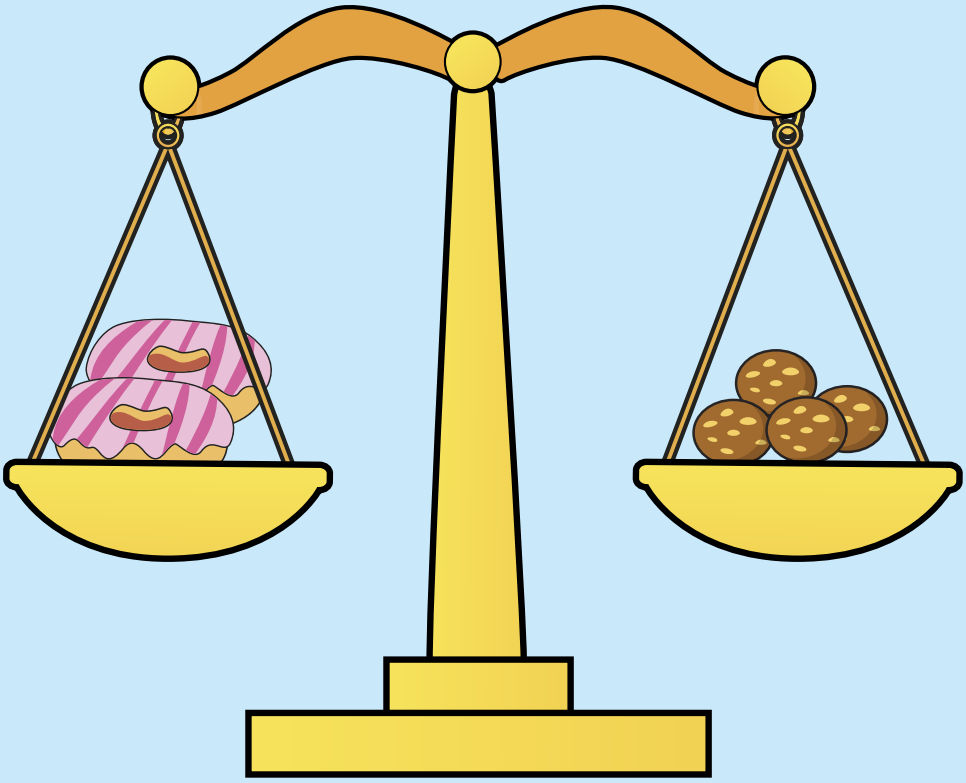

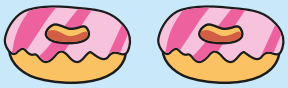 = 100 g

Use this information to complete the sentences.

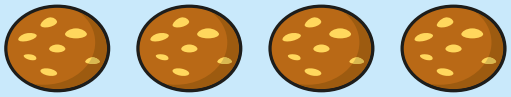 = ☐ g

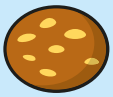 = ☐ g

☐ 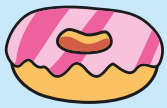 = 1 kg

© White Rose Maths 2020

8

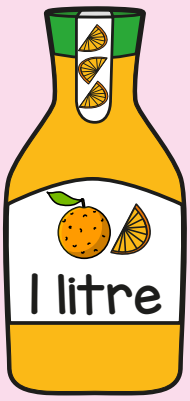

Filip has a 1 litre bottle of juice.

He pours 3 glasses of juice.

There is 225 ml in each glass.

How much juice is left in the bottle?

ml

© White Rose Maths 2020

Answers

1. ml

2. g

3. 50 g

   60 g

4. 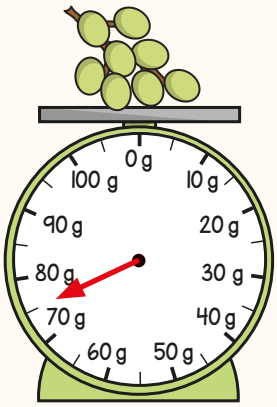

5. 500 g < 5 kg

   500 g + 200 g = 450 g + 250 g

   2 litres 100 ml > 1 litre 850 ml

6. 1 litre 750 ml

7. 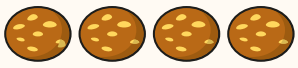 = 100 g

   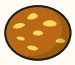 = 25 g

   20 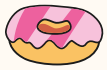 = 1 kg

8. 325 ml

© White Rose Maths 2020